ORANGE

ASSIGNMENT–26

Marks Obtained: _____

Student's Name: _____ Section: _____

Roll Number: _____ Date: _____

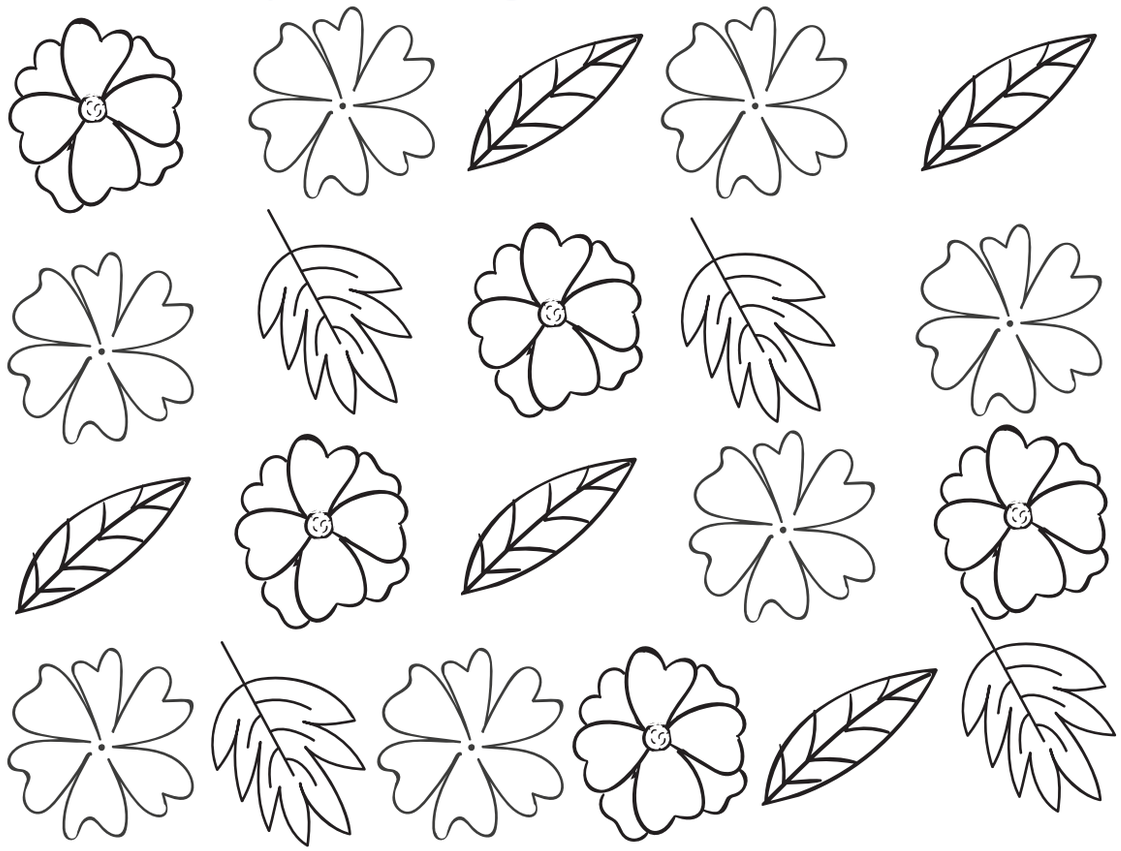

A. Colour the flowers red or yellow and leaves green.

B. Count and write the total number of each item. Tick the one which is maximum and cross the one which is minimum in number.

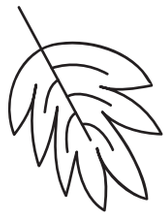	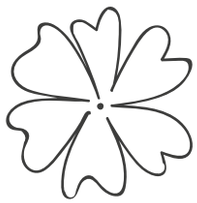	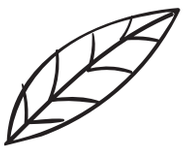	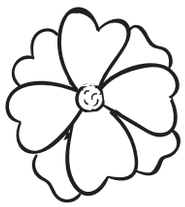